basic education

Department:
Basic Education
REPUBLIC OF SOUTH AFRICA

# NATIONAL SENIOR CERTIFICATE

## GRADE 12

## ELECTRICAL TECHNOLOGY: ELECTRONICS

## NOVEMBER 2022

**MARKS: 200**

**TIME: 3 hours**

**This question paper consists of 25 pages, a 1-page formula sheet and a 4-page answer sheet.**

Copyright reserved

## INSTRUCTIONS AND INFORMATION

1. This question paper consists of SIX questions.

2. Answer ALL the questions.

3. Answer the following questions on the attached ANSWER SHEETS:

   QUESTIONS 4.2.2 and 4.7.3
   QUESTIONS 5.2.4 and 5.3.4
   QUESTIONS 6.2.3 and 6.6.2

4. Write your centre number and examination number on every ANSWER SHEET and hand them in with your ANSWER BOOK, whether you have used them or not.

5. Sketches and diagrams must be large, neat and FULLY LABELLED.

6. Show ALL calculations and round off answers correctly to TWO decimal places.

7. Number the answers correctly according to the numbering system used in this question paper.

8. You may use a non-programmable calculator.

9. Calculations must include:

   9.1 Formulae and manipulations where needed

   9.2 Correct replacement of values

   9.3 Correct answer and relevant units where applicable

10. A formula sheet is attached at the end of this question paper.

11. Write neatly and legibly.

## QUESTION 1: MULTIPLE-CHOICE QUESTIONS

Various options are provided as possible answers to the following questions. Choose the answer and write only the letter (A–D) next to the question numbers (1.1 to 1.15) in the ANSWER BOOK, e.g. 1.16 D.

1.1 A/An … is an occurrence when a serious or unexpected dangerous situation occurs that requires immediate attention.

A evacuation procedure
B non-critical incident
C critical incident
D unsafe condition (1)

1.2 The total opposition against the flow of alternating current in an RLC circuit is the ...

A inductive reactance.
B impedance.
C capacitive reactance.
D inductance. (1)

1.3 When decreasing frequency to below resonance in a series RLC resonance circuit, the …

A impedance increases and the circuit becomes inductive.
B voltage drop across the inductor and capacitor increases.
C impedance decreases and the circuit becomes capacitive.
D impedance increases and the circuit becomes capacitive. (1)

1.4 The opposition to AC current flow caused by a capacitor will increase when the ...

A capacitance is decreased.
B frequency is increased.
C voltage is decreased.
D current is increased. (1)

1.5 If the emitter of the UJT is supplied with sufficient current, its operating point will continue falling until the ... is reached.

A cut-off voltage
B pinch-off voltage
C valley point voltage
D breakdown voltage (1)

1.6 A Darlington transistor amplifier develops a very low output impedance when used as common ...

A base.
B emitter.
C collector.
D drain. (1)

1.7 An op-amp circuit without any feedback has ... gain.

A closed-loop
B forward-loop
C reverse-loop
D open-loop (1)

1.8 The pin that sets the voltage at which the 555 will trigger is known as ...

A output.
B discharge.
C threshold.
D reset. (1)

1.9 A ... is used to eliminate switch bounce in electronics circuits.

A monostable multivibrator
B audio amplifier
C astable multivibrator
D oscillator (1)

1.10 A circuit used in an audio mixer to individually amplify or attenuate each input signal is the ...

A comparator
B Schmitt trigger
C summing amplifier
D inverting op amp (1)

1.11 A basic op-amp comparator circuit uses ...

A feedback.
B positive feedback.
C negative feedback.
D no feedback. (1)

1.12 A ... produces an output which is directly proportional to the rate of change of the input signal.

A passive RC integrator
B comparator
C passive RC differentiator
D non-inverting amplifier (1)

Copyright reserved 

1.13 A circuit that passes a chosen range of frequencies and blocks frequencies higher and lower than that range is called a ...

A high pass filter.
B low pass filter.
C medium pass filter.
D band-pass filter. (1)

1.14 When a circuit experiences a loss of signal power between its input and output, it is called ...

A amplification.
B noise.
C attenuation.
D oscillation. (1)

1.15 The bandwidth of a common emitter RC amplifier falls between the ...

A upper frequencies.
B midrange frequencies at the -3 dB roll-off points.
C critical frequencies.
D input capacitance of the transistor. (1)

**[15]**

## QUESTION 2: OCCUPATIONAL HEALTH AND SAFETY

2.1 State TWO human rights in the workplace that ensure that the dignity of the employer is not infringed. (2)

2.2 State TWO evacuation steps to be followed when an emergency alarm is sounded in a workshop. (2)

2.3 Explain why the misuse of equipment in a workshop could cause a health or safety threat. (2)

2.4 Refer to victimisation at the workplace and state TWO actions that are forbidden by the employer. (2)

2.5 State TWO types of risk analysis reports done by the health and safety representative. (2)

**[10]**

## QUESTION 3: RLC CIRCUITS

3.1 Explain the term *inductance* with reference to RLC circuits connected to an AC supply. (2)

3.2 Draw the phasor diagrams for FIGURES 3.2.1 and 3.2.2 in the ANSWER BOOK.

3.2.1

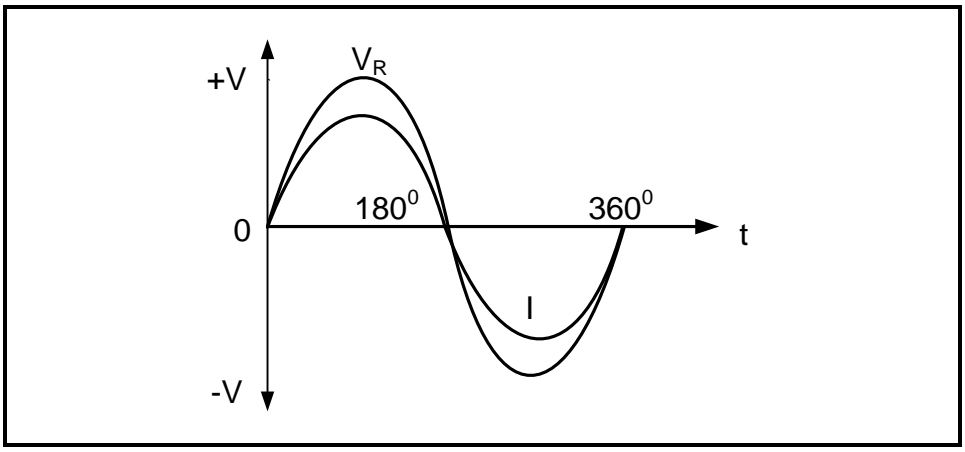


**FIGURE 3.2.1: VOLTAGE AND CURRENT WAVEFORMS** (2)

3.2.2

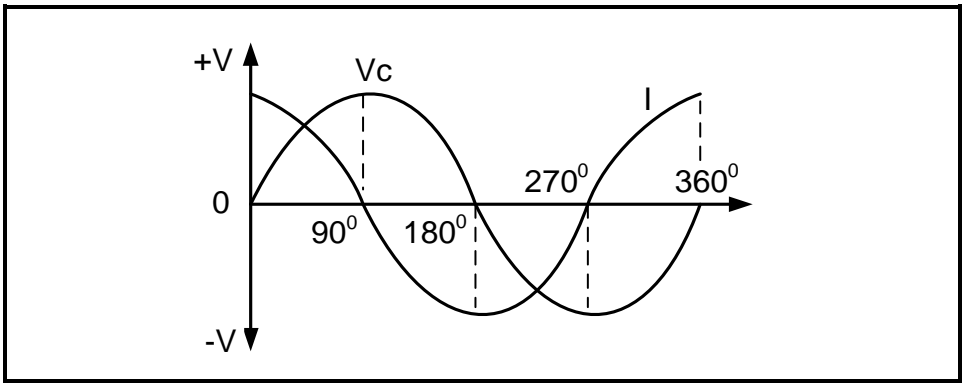


**FIGURE 3.2.2: VOLTAGE AND CURRENT WAVEFORMS** (2)

3.3 A series RLC circuit with a resistance of 25 Ω, an inductive reactance of 94 Ω and a capacitive reactance of 13 Ω is connected across a 150 V/60 Hz AC supply. Answer the questions that follow.

Given:

$R = 25\ \Omega$
$X_C = 13\ \Omega$
$X_L = 94\ \Omega$
$V_T = 150\ V$
$f = 60\ Hz$

3.3.1 Calculate the impedance of the circuit. (3)

3.3.2 Calculate the phase angle of the circuit. (3)

3.3.3 Calculate the value of the inductor. (3)

3.3.4 Explain what is meant by a *lagging power factor*. (1)

3.3.5 Explain why the current and the voltage waveforms are in phase in a series RLC resonance circuit. (2)

3.

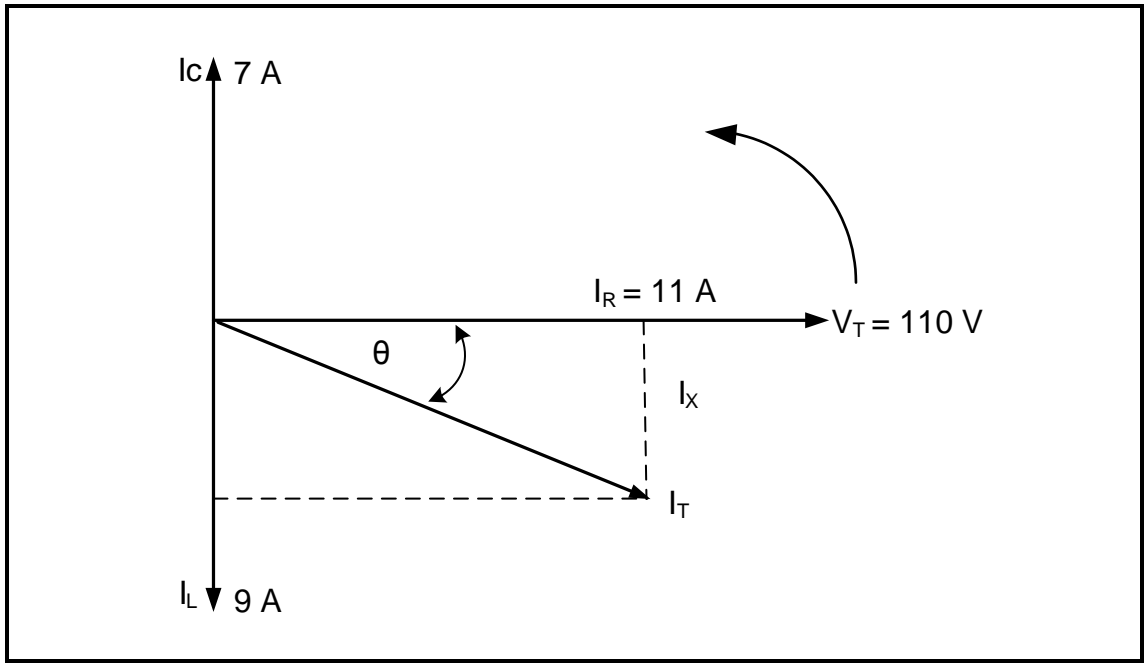

**FIGURE 3.4: PARALLEL RLC PHASOR DIAGRAM**

4 Refer to FIGURE 3.4 and answer the questions that follow.

Given:

$I_L$ = 9 A
$I_C$ = 7 A
$I_R$ = 11 A
$V_T$ = 110 V

3.4.1 Calculate the total current. (3)

3.4.2 Calculate the power factor. (3)

3.4.3 Calculate the total power. (3)

3.4.4 State, with a reason, whether the circuit has a leading or lagging power factor. (2)

3.

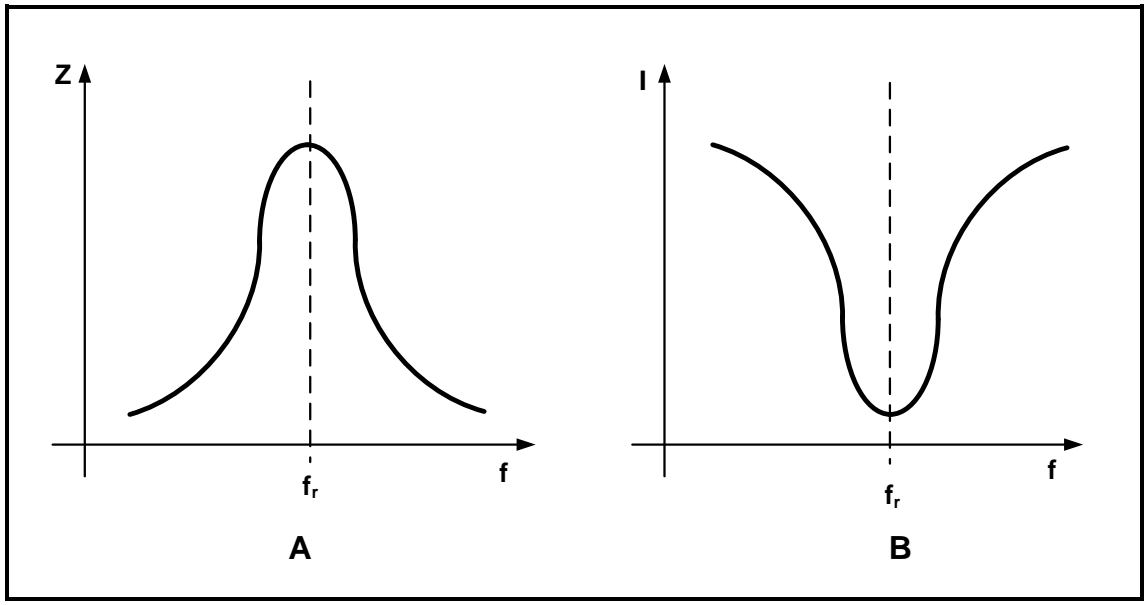

**FIGURE 3.5: IMPEDANCE AND CURRENT RESPONSE CURVES**

5 Refer to FIGURE 3.5 and answer the questions that follow.

3.5.1 Name the circuit that produces the response at **A** and **B** in FIGURE 3.5. (2)

3.5.2 Discuss the difference between the *impedance* and *current* at resonant frequency. (2)

3.5.3 Describe what happens to impedance when the frequency increases in FIGURE 3.5 **A**. (2)

**[35]**

## QUESTION 4: SEMICONDUCTOR DEVICES

4.

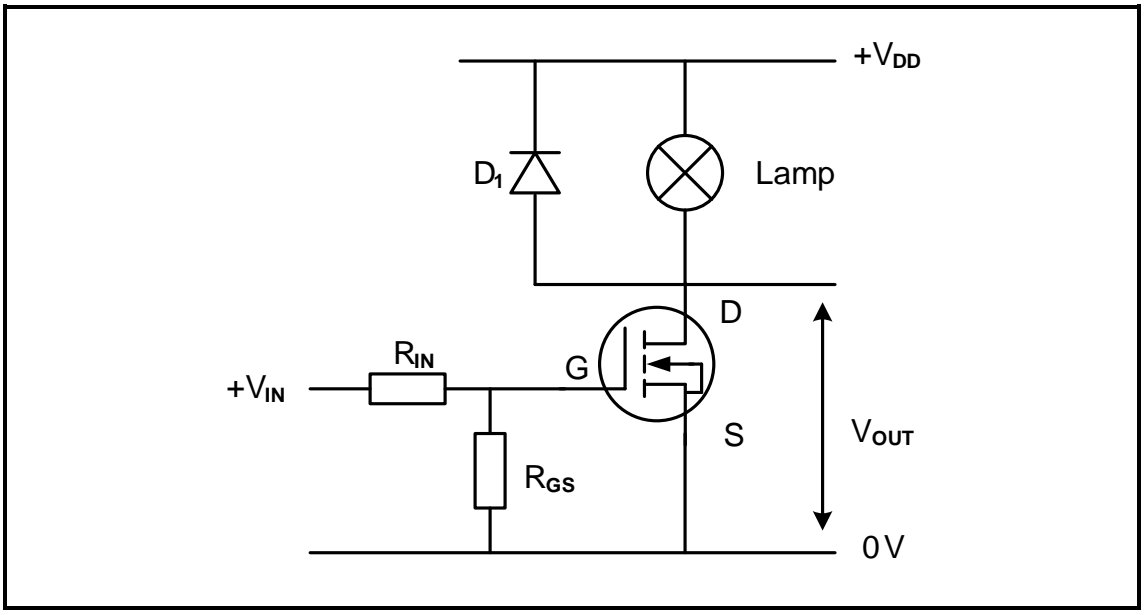

**FIGURE 4.1: MOSFET AS A SWITCH**

1 Refer to FIGURE 4.1 and answer the questions that follow.

4.1.1 Identify the type of MOSFET used in this circuit. (1)

4.1.2 Explain how an increase in $V_{GS}$ would affect the MOSFET in the circuit. (3)

4.

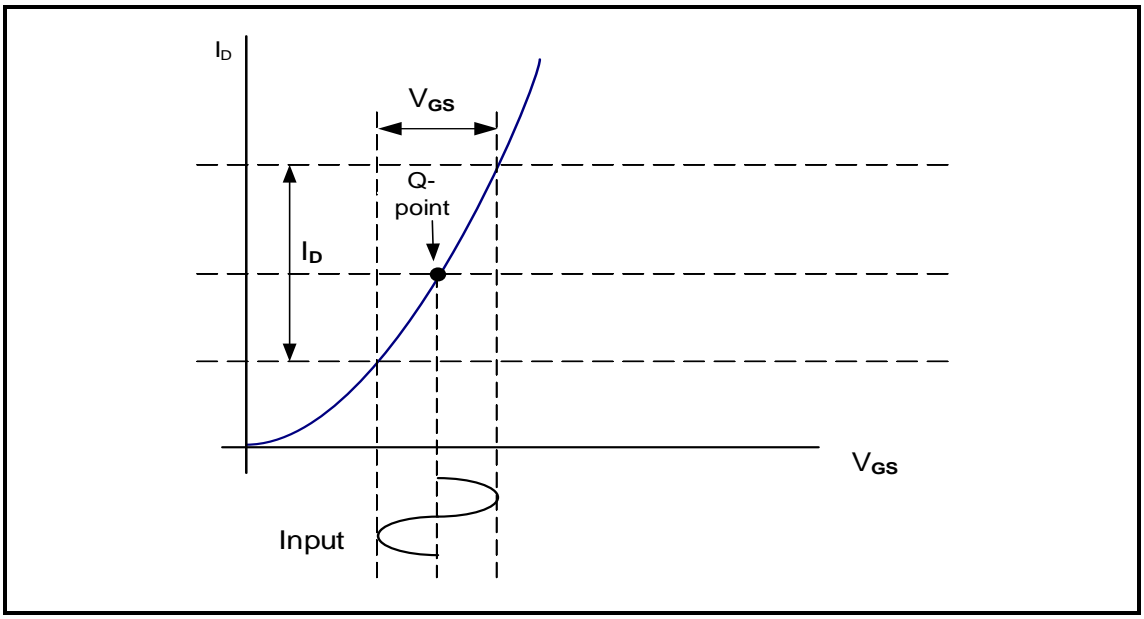

**FIGURE 4.2: CHARACTERISTIC CURVE**

2 Refer to FIGURE 4.2 and answer the questions that follow.

4.2.1 Identify the characteristic curve in FIGURE 4.2. (1)

4.2.2 Draw the output waveform on the ANSWER SHEET for QUESTION 4.2.2. (3)

4.

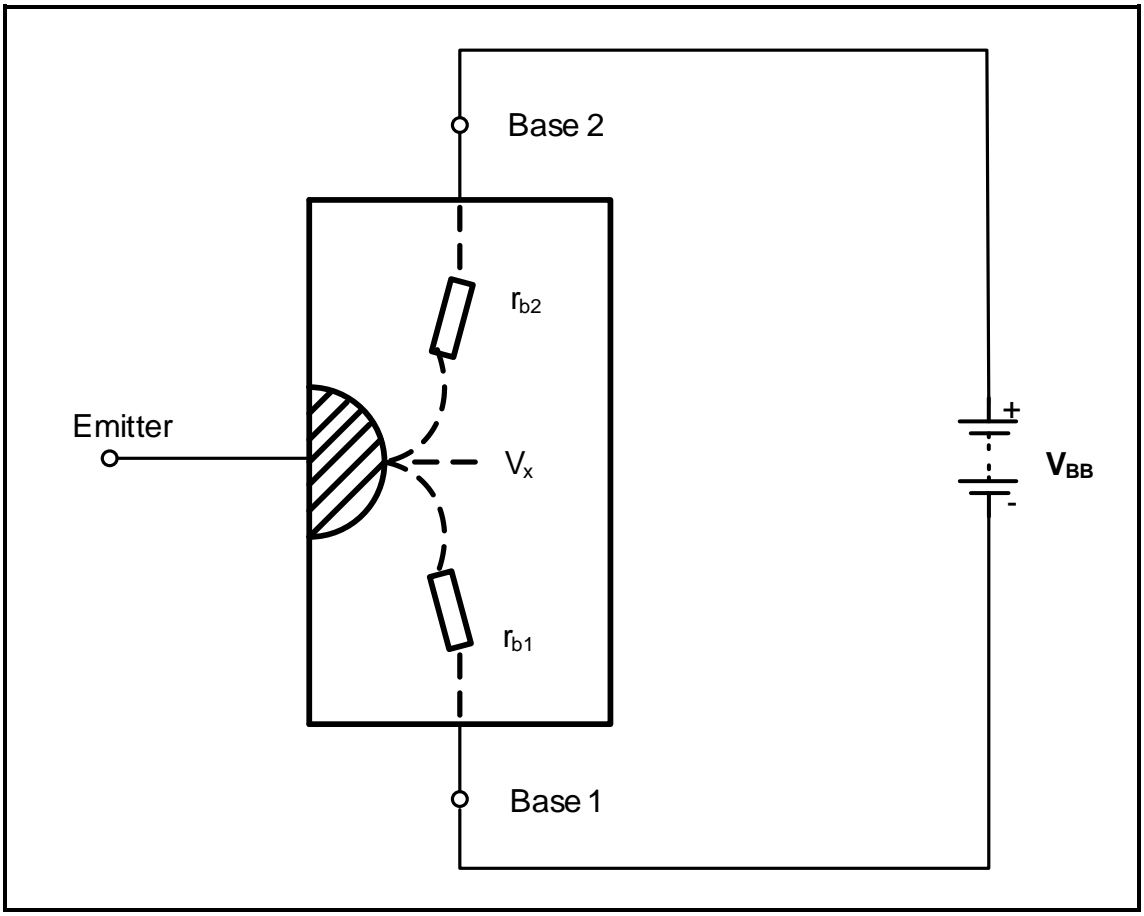

**FIGURE 4.3: OPERATIONAL REPRESENTATION OF THE UJT**

3 Refer to FIGURE 4.3 and answer the questions that follow.

4.3.1 State ONE application of the UJT. (1)

4.3.2 Explain what happens when the external voltage ($V_{BB}$) is applied to the base terminals of the UJT. (2)

4.3.3 A UJT characteristic curve shows three main regions of operation, namely cut-off, negative resistance and saturation.

Describe the operation of the UJT in the negative resistance region. (3)

4.

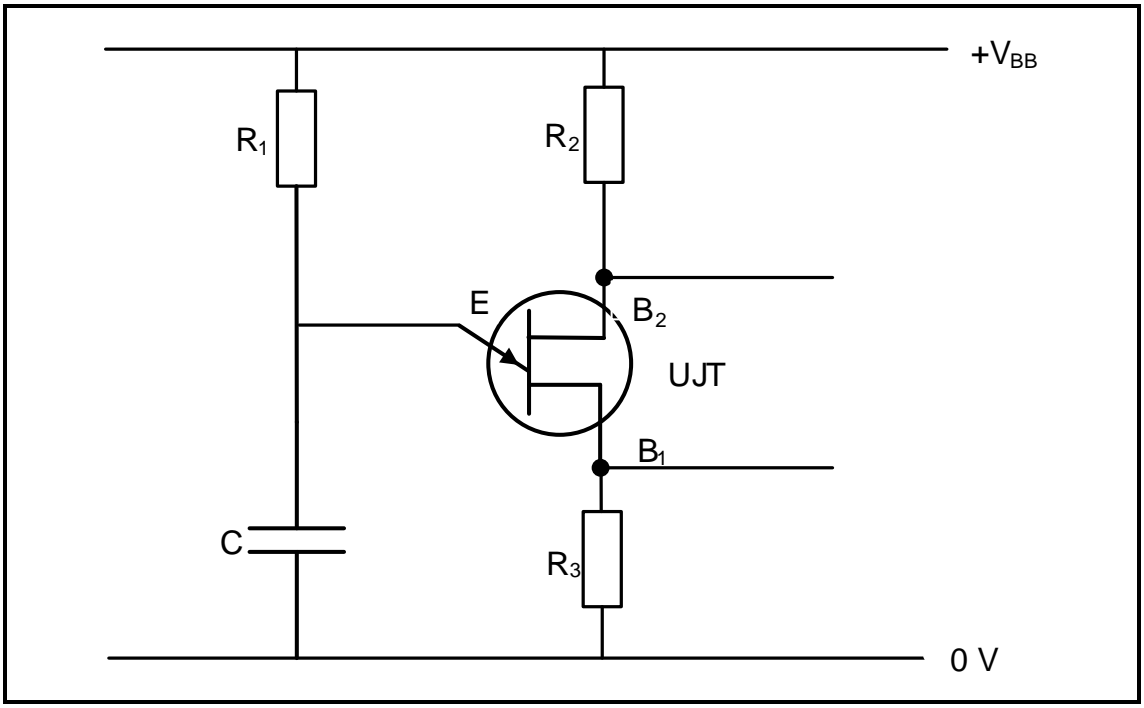

**FIGURE 4.4**

4 Refer to FIGURE 4.4 and answer the questions that follow.

4.4.1 Identify the circuit diagram in FIGURE 4.4. (1)

4.4.2 Discuss the operation of the circuit in FIGURE 4.4. (4)

4.

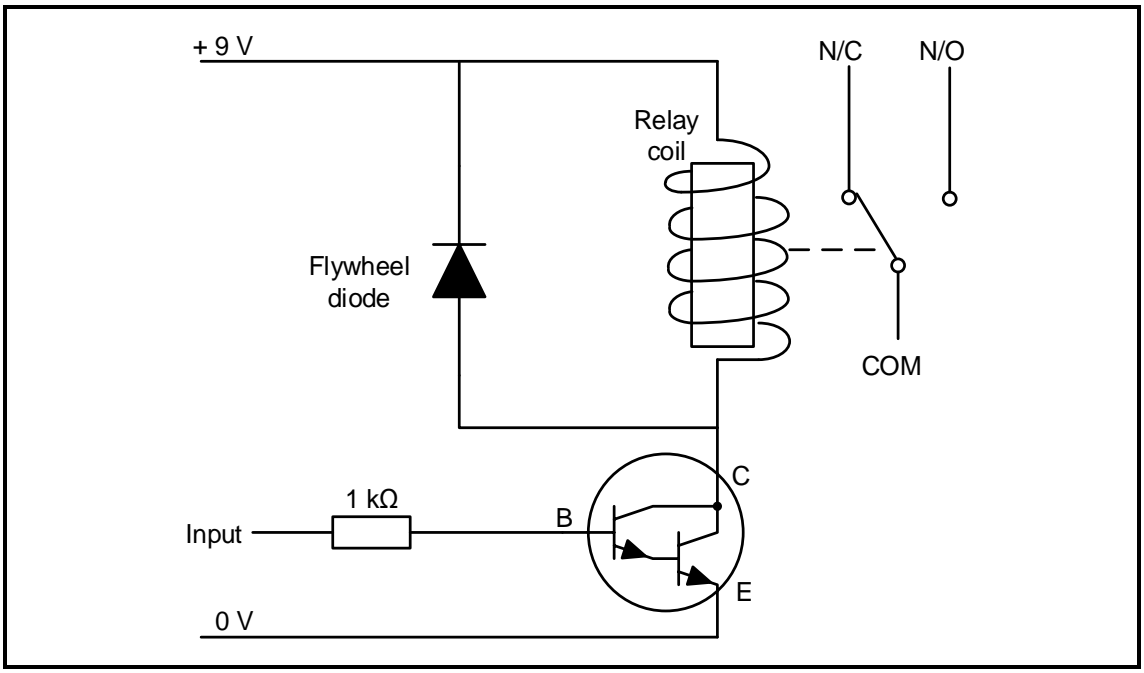

**FIGURE 4.5: DARLINGTON TRANSISTOR CIRCUIT**

5 Refer to FIGURE 4.5 and answer the questions that follow.

4.5.1 State the application of the circuit in FIGURE 4.5. (1)

4.5.2 State the function of the flywheel diode in the circuit diagram. (1)

4.5.3 Describe why the N/O contact will close when a supply is connected to the circuit. (3)

4.

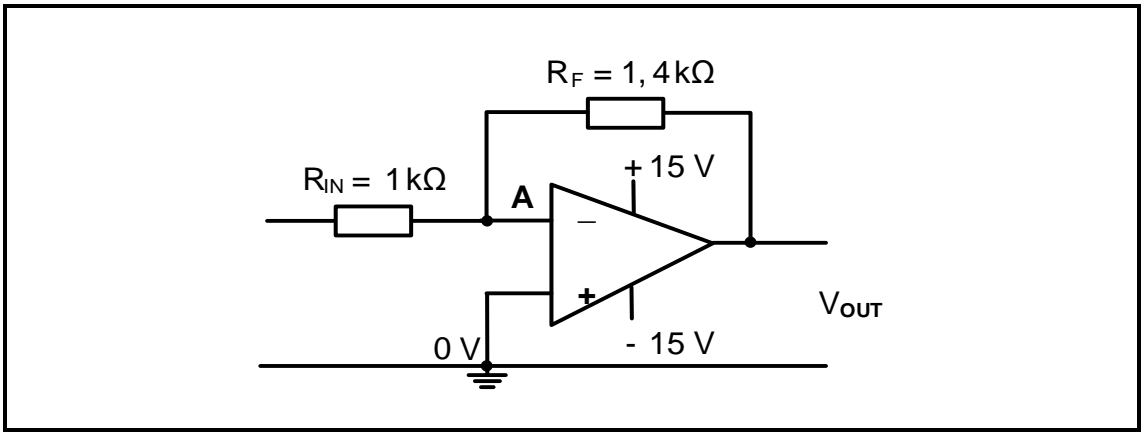

**FIGURE 4.6: INVERTING OPERATIONAL AMPLIFIER**

6 Refer to FIGURE 4.6 and answer the questions that follow.

4.6.1 State the voltage at point **A**. (1)

4.6.2 Calculate the gain of the op amp. (3)

4.6.3 State the phase relationship between the input and the output signal when an AC signal is applied to the input. (1)

4.

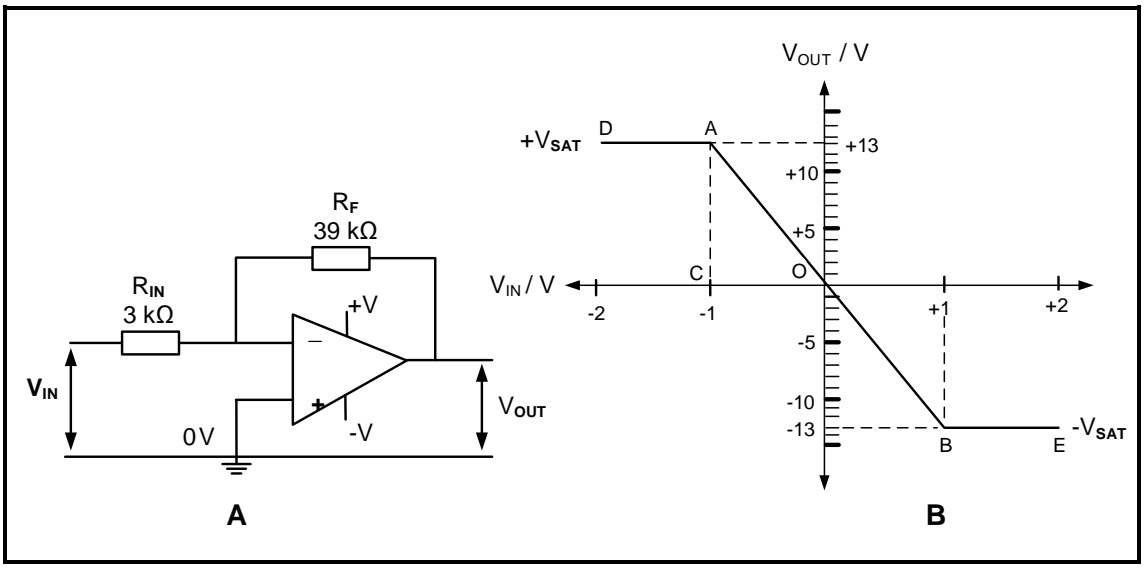

**FIGURE 4.7: INVERTING OPERATIONAL AMPLIFIER**

7 Refer to FIGURE 4.7 and answer the questions that follow.

4.7.1 Identify the saturation regions in FIGURE 4.7 **B**. (2)

4.7.2 Calculate the gain by using the voltage values on FIGURE 4.7 **B**. (3)

4.7.

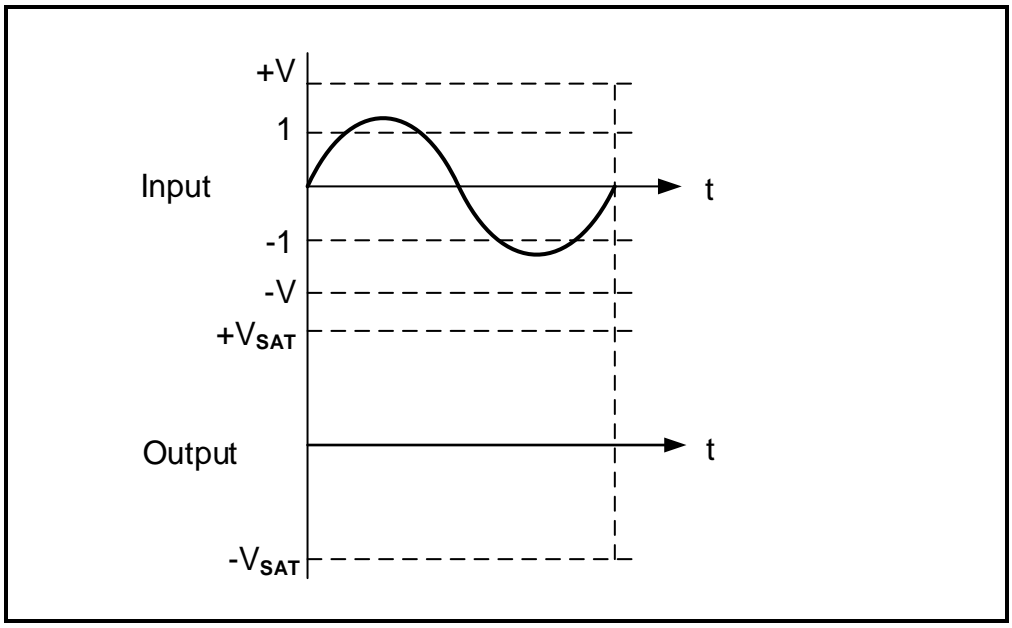

**FIGURE 4.7.3** (3)

3 Draw the output waveform on the ANSWER SHEET for QUESTION 4.7.3 when the op amp is saturated.

4.7.4 State THREE advantages of increasing the value of $R_F$. (3)

4.

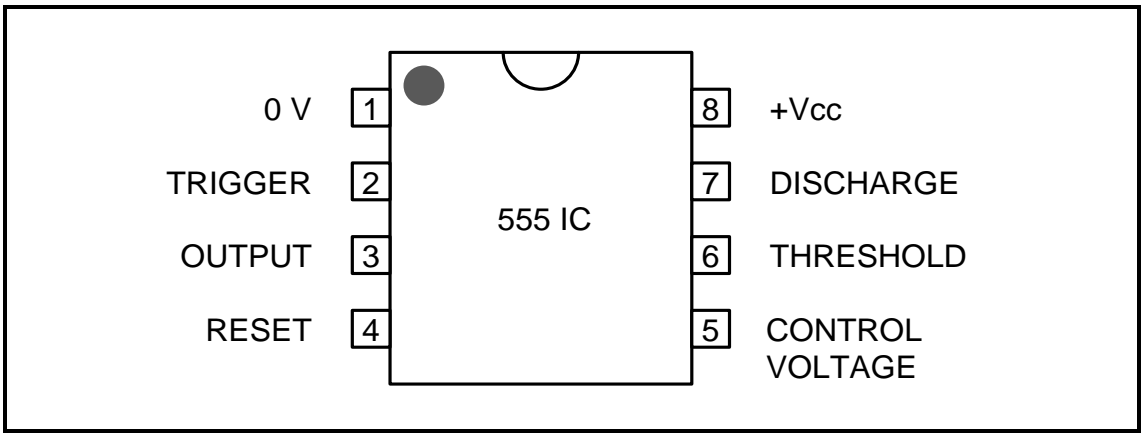

**FIGURE 4.8: 555 IC PIN LAYOUT**

8 Refer to FIGURE 4.8 and answer the questions that follow

4.8.1 State the function of pin 7. (1)

4.8.2 Describe how the 555 IC is triggered with reference to pin 2. (4)

**[45]**

## QUESTION 5: SWITCHING CIRCUITS

5.1 State the difference between a *monostable multivibrator* and an *astable multivibrator* with reference to their output states. (2)

5.

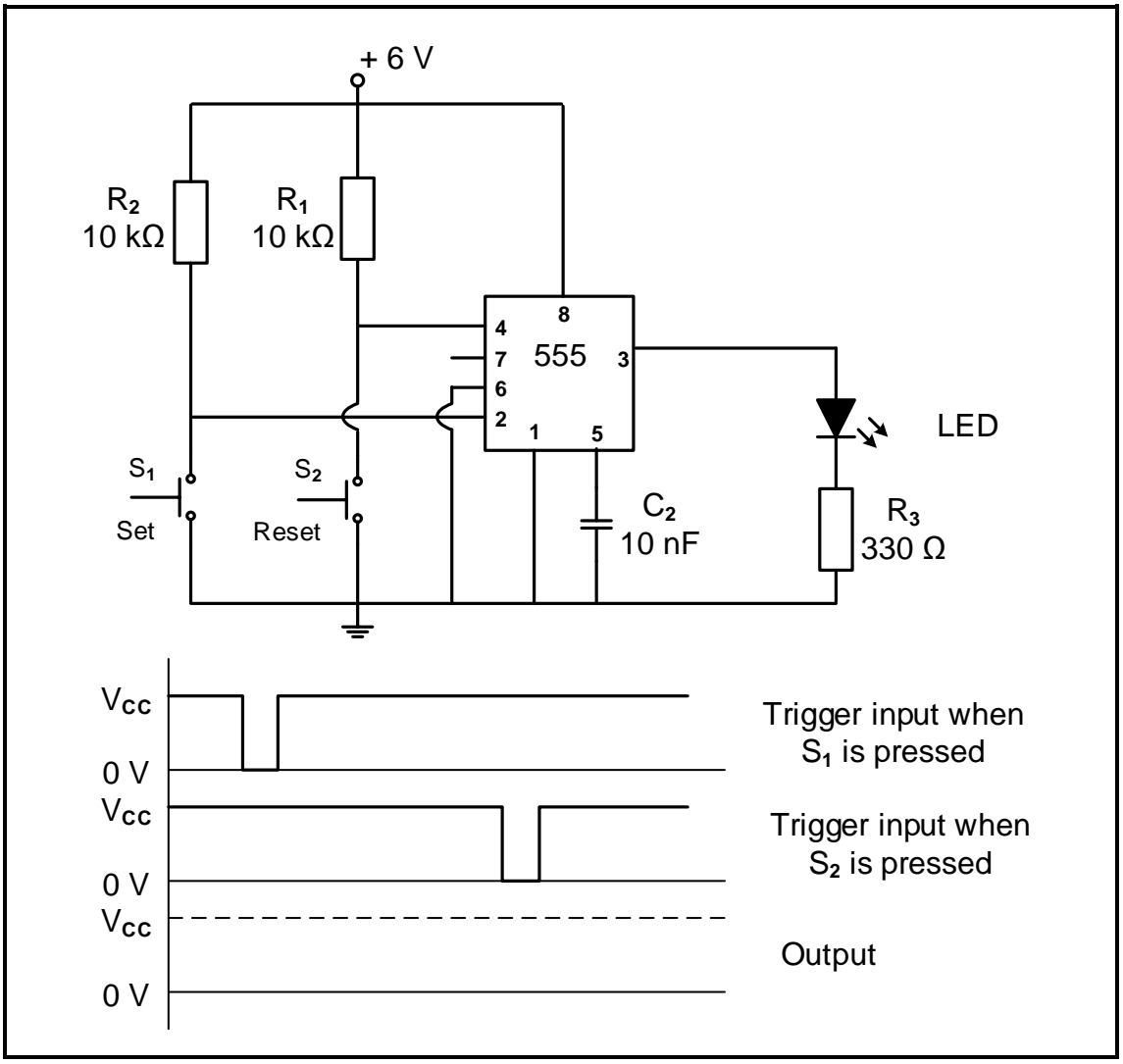

**FIGURE 5.2: BISTABLE MULTIVIBRATOR**

2 FIGURE 5.2 shows a bistable multivibrator using a 555 IC. Answer the questions that follow.

5.2.1 State ONE application of a bistable multivibrator. (1)

5.2.2 Explain why threshold pin 6 is connected directly to ground. (3)

5.2.3 Explain what will happen to the input voltage on pin 2 if resistor $R_2$ is disconnected from the supply leaving it as an open circuit. (2)

5.2.4 Draw the output waveform on the ANSWER SHEET for QUESTION 5.2.4. (3)

5.

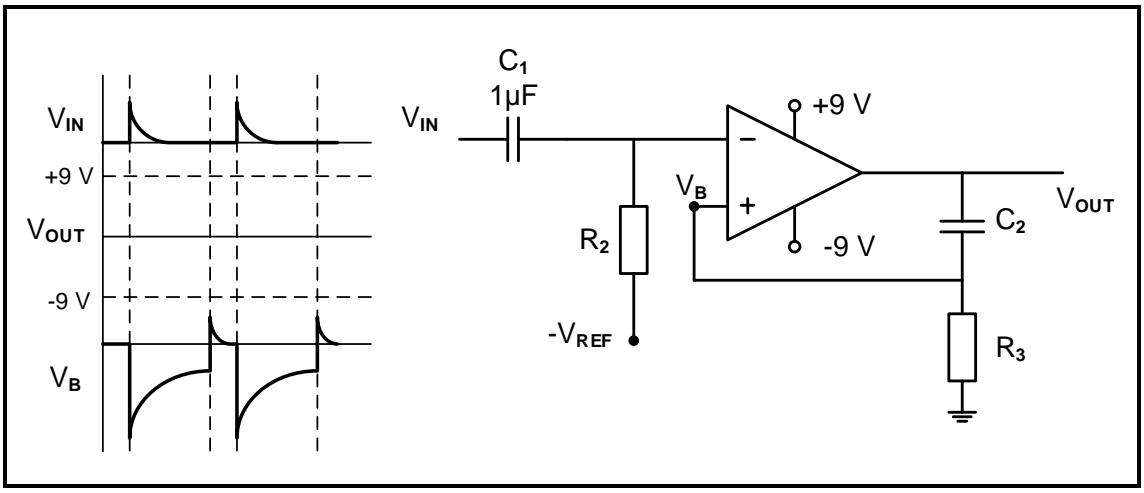

**FIGURE 5.3: 741 IC MONOSTABLE MULTIVIBRATOR**

3 FIGURE 5.3 shows a 741 monostable multivibrator circuit in its natural resting condition. Answer the questions that follow.

5.3.1 State the purpose of $C_2$ and $R_3$. (2)

5.3.2 Determine the voltage at the non-inverting input ($V_B$) when capacitor $C_2$ is fully charged to the saturation voltage of 9 V and no current flows through $R_3$. (1)

5.3.3 Explain what happens to the output voltage the moment a positive input pulse is applied to the inverting input. (3)

5.3.4 Draw the output waveform on the ANSWER SHEET for QUESTION 5.3.4. (4)

5.

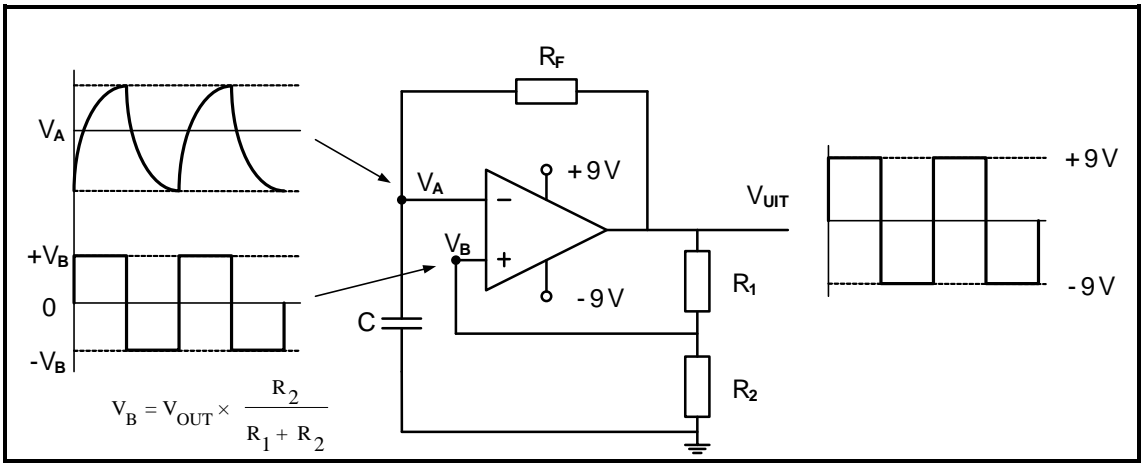

**FIGURE 5.4: 741 IC ASTABLE MULTIVIBRATOR**

4 Refer to FIGURE 5.4 below and answer the questions that follow.

5.4.1 Determine the polarity of $V_B$ when the output is positive. (1)

5.4.2 Refer to $V_A$ and $V_B$ and state when the output changes from +9 V to –9 V. (1)

5.4.3 Describe how an increase in the value of $R_F$ affects the operation of the circuit. (3)

5.

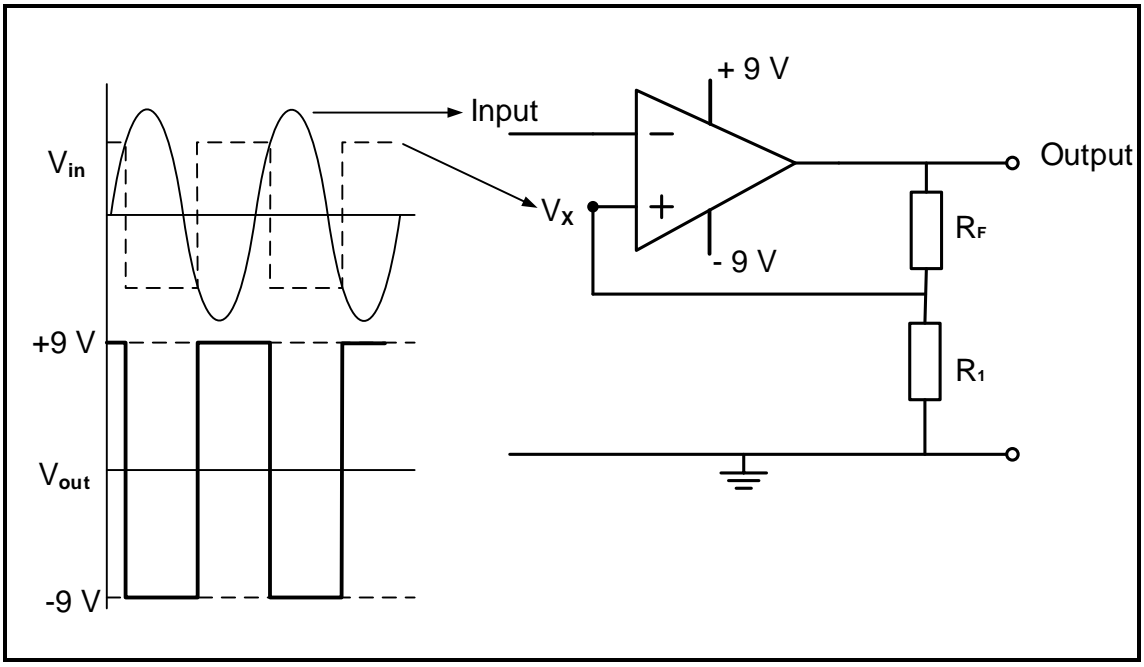

**FIGURE 5.5: SCHMITT TRIGGER**

5 Refer to FIGURE 5.5 and answer the questions that follow.

5.5.1 Determine the saturation voltages of the Schmitt trigger. (1)

5.5.2 Explain the purpose of $R_F$ and $R_1$ in the circuit. (2)

5.5.3 State when the output changes from high to low. (2)

5.

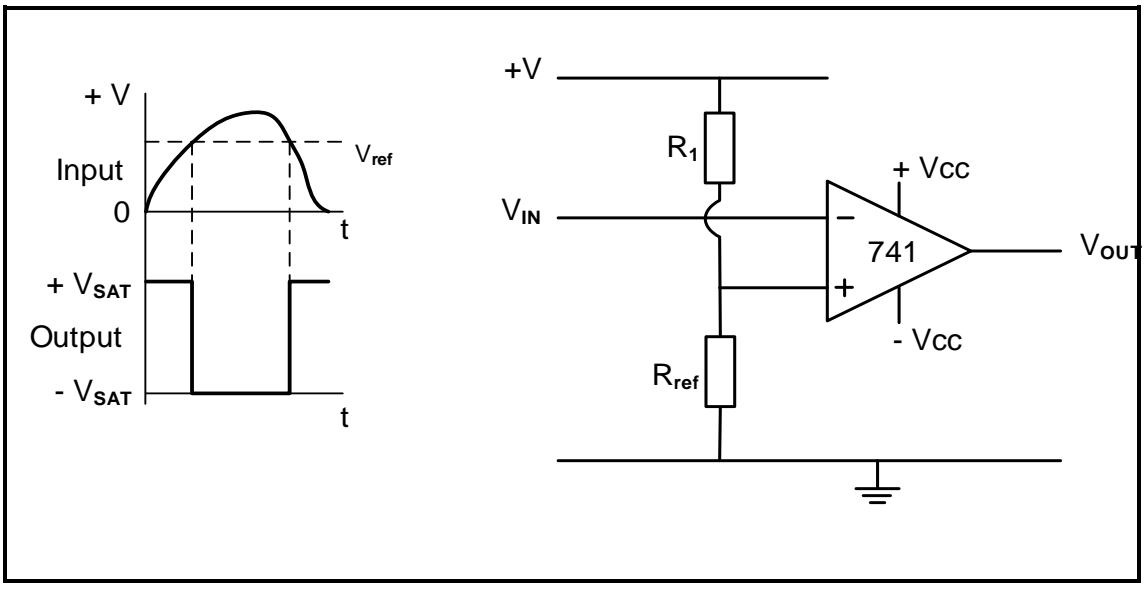

**FIGURE 5.6: OP-AMP COMPARATOR** (3)

6 Explain the operation of the circuit in FIGURE 5.6.

5.

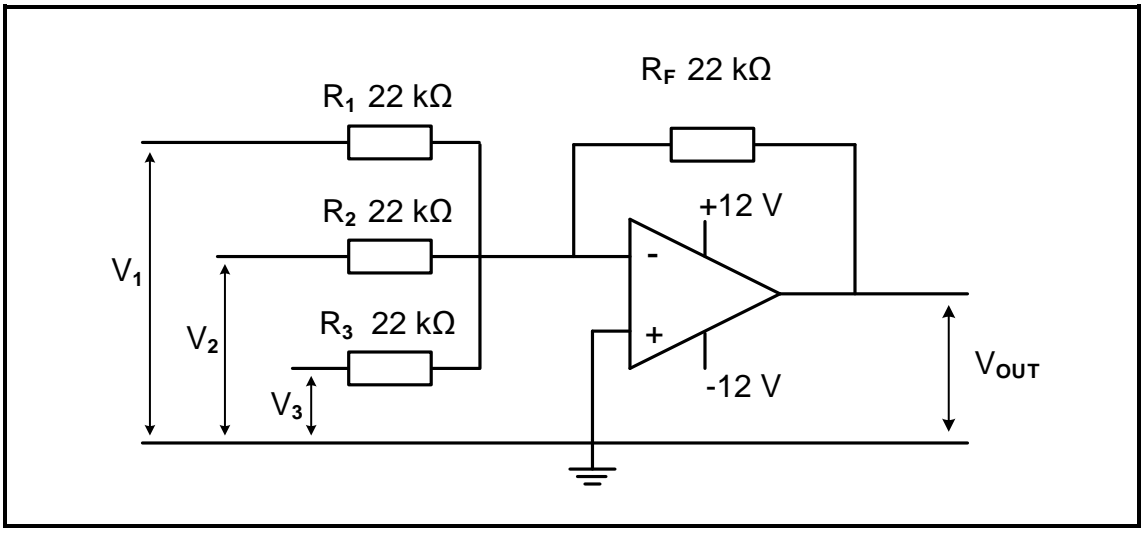

**FIGURE 5.7: OP-AMP CIRCUIT**

7 Refer to FIGURE 5.7 and answer the questions that follow.

Given:

$R_1 = R_2 = R_3 = R_F$ = 22 kΩ
$V_s$ = +12 V/-12 V
$V_1$ = 0,9 V
$V_2$ = 1,2 V
$V_3$ = 2,1 V

5.7.1 Identify the op-amp circuit in FIGURE 5.7. (1)

5.7.2 Determine the gain of the amplifier. Motivate your answer. (2)

5.7.3 Calculate the output voltage. (3)

5.7.4 Explain the effects of increasing the value of the feedback resistor. (2)

5.

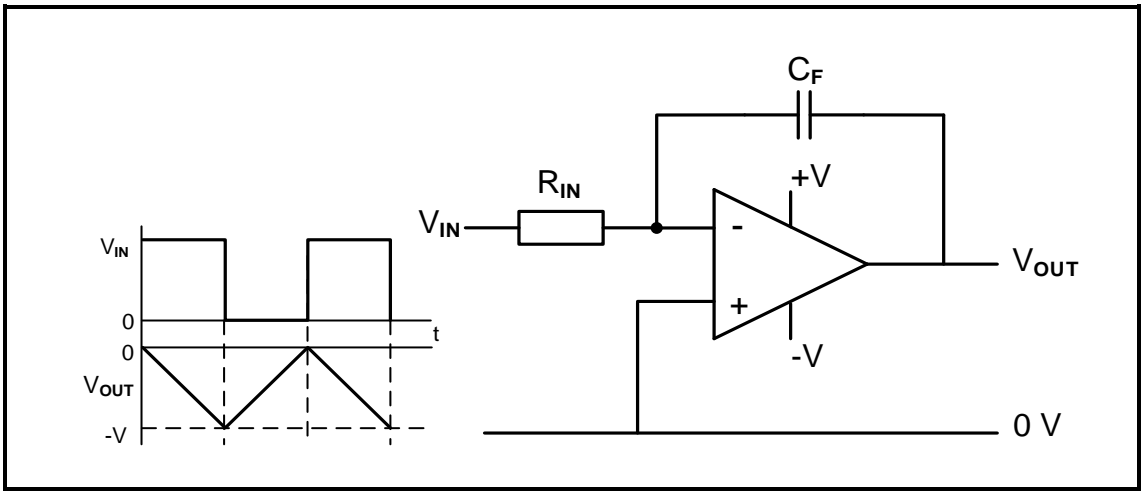

**FIGURE 5.8: OP-AMP INTEGRATOR**

8 Refer to FIGURE 5.8 and answer the questions that follow.

5.8.1 State TWO factors that determine the output voltage of the circuit at any time. (2)

5.8.2 Explain why capacitor $C_F$ charges at a fixed linear rate towards –V when a positive square wave is fed to the input. (4)

5.8.3 Explain the effect of a long RC time constant on the output. (2)
**[50]**

## QUESTION 6: AMPLIFIERS

6.1 State TWO categories of amplifiers. (2)

6.

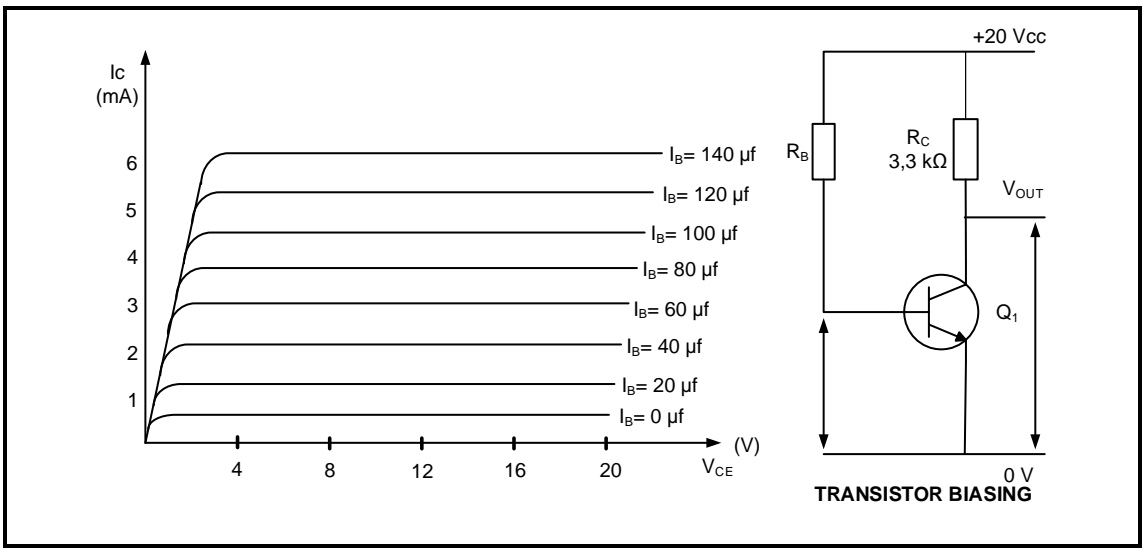

**FIGURE 6.2: CHARACTERISTIC CURVE OF A TRANSISTOR CIRCUIT**

2 Refer to FIGURE 6.2 and answer the questions that follow.

6.2.1 Determine the maximum voltage across the collector emitter terminal of the transistor. (1)

6.2.2 Calculate the maximum collector current in FIGURE 6.2. (3)

6.2.3 Draw the load line for the amplifier in FIGURE 6.2 on ANSWER SHEET 6.2.3. (2)

6.2.4 Indicate the bias point on the load line on ANSWER SHEET 6.2.3 when the amplifier in FIGURE 6.2 is biased as a Class A amplifier. (1)

6.2.5 Determine the value of the collector current at the class A bias point. (1)

6.

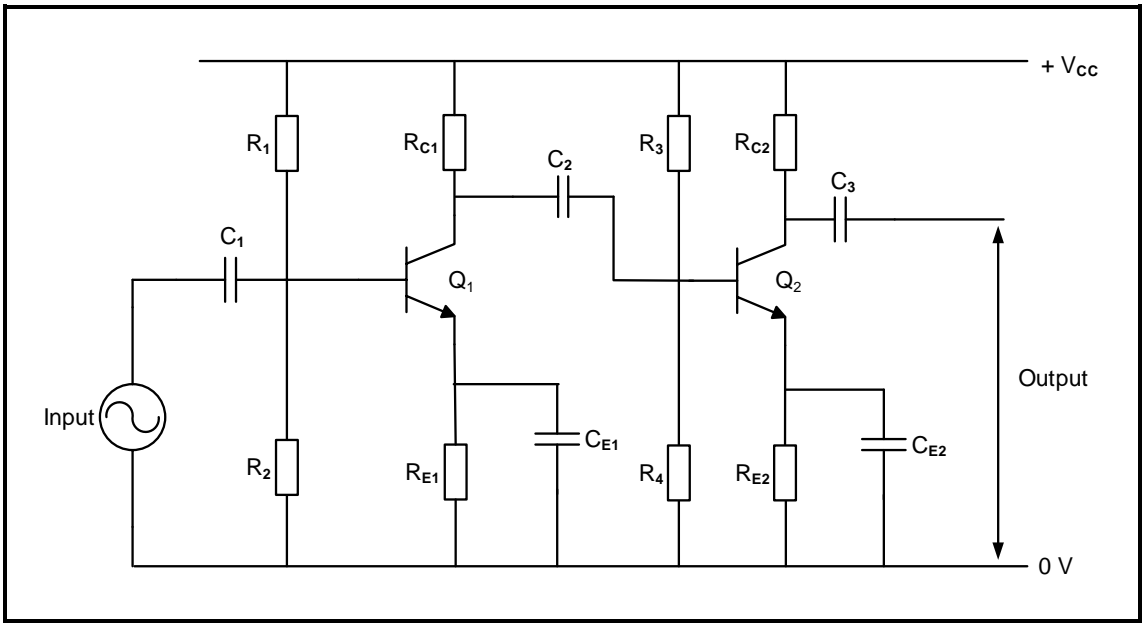

**FIGURE 6.3: TWO-STAGE RC-COUPLED AMPLIFIER**

3 Refer to FIGURE 6.3 and answer the questions that follow.

6.3.1 State the function of $R_1$ and $R_2$. (2)

6.3.2 Explain why the values of the coupling capacitors are purposely selected to be as large as possible. (1)

6.3.3 State the purpose of $R_E$. (2)

6.3.4 Describe the function of the RC coupling. (2)

6.

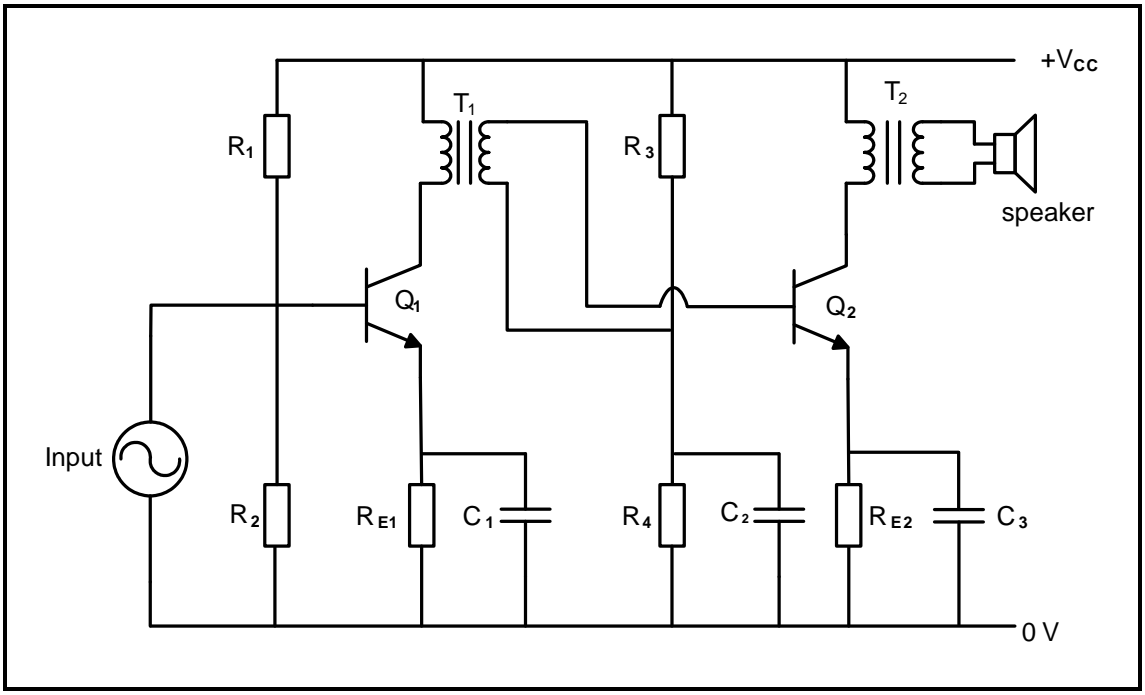

**FIGURE 6.4: TWO-STAGE TRANSFORMER-COUPLED AMPLIFIER**

4 Refer to FIGURE 6.4 and answer the questions that follow.

6.4.1 State ONE application of the transformer-coupled amplifier. (1)

6.4.2 State TWO advantages of the circuit in FIGURE 6.4. (2)

6.4.3 Name TWO devices, apart from the speaker, that can be connected across the terminals of transformer $T_2$. (2)

6.

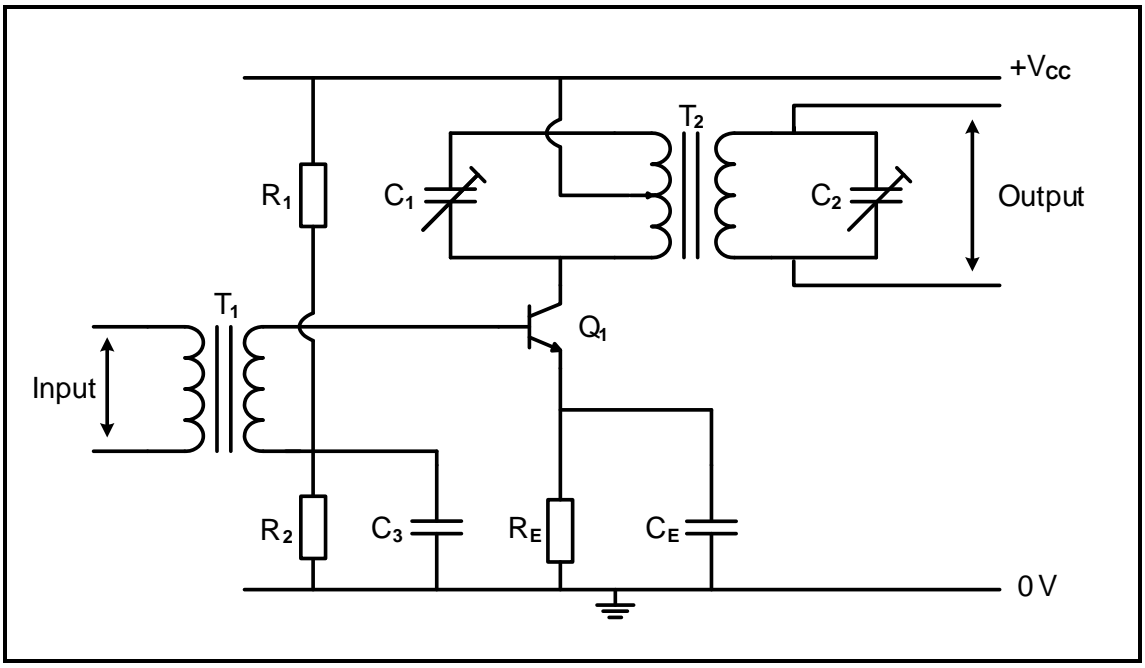

**FIGURE 6.5: RADIO-FREQUENCY AMPLIFIER**

5 FIGURE 6.5 below represent the radio-frequency amplifier. Answer the questions that follow.

6.5.1 State ONE purpose of $C_E$. (1)

6.5.2 Describe the functions of the radio-frequency amplifier. (2)

6.5.3 Explain why variable pre-set capacitors $C_1$ and $C_2$ have been used with transformer $T_2$. (2)

6.

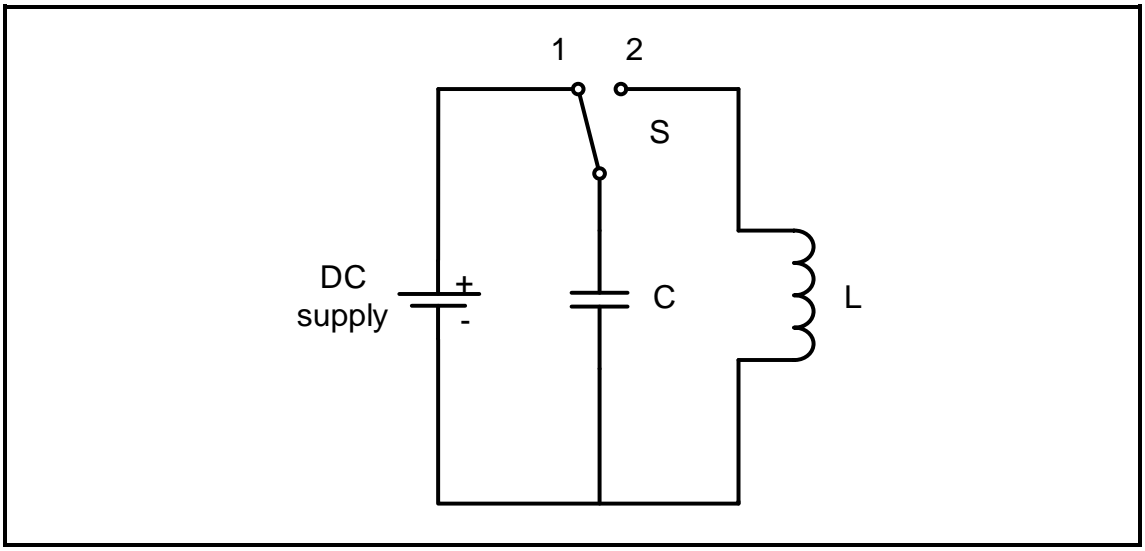

**FIGURE 6.6: TANK CIRCUIT**

6 Refer to FIGURE 6.6 and answer the questions that follow.

6.6.1 Describe what would occur when switch S is moved to position 2. (2)

6.6.2 Draw the voltage waveform across the capacitor on the ANSWER SHEET for QUESTION 6.6.2 after the switch is moved to position 2. (3)

6.6.3 State how the frequency of this tank circuit can be increased. (1)

6.

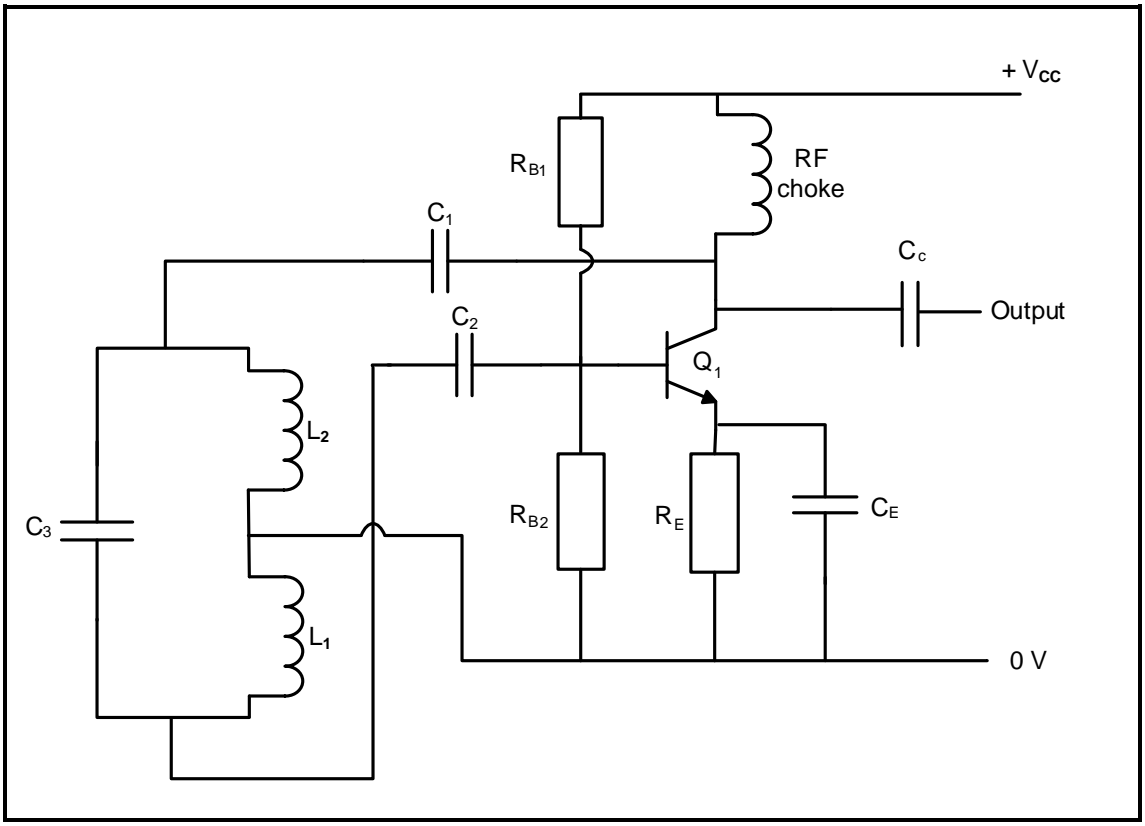

**FIGURE 6.7: HARTLEY OSCILLATOR CIRCUIT DIAGRAM**

7 Study FIGURE 6.7 and answer the questions that follow.

6.7.1 State ONE application of the Hartley oscillator. (1)

6.7.2 State the function of $C_1$ and $C_2$. (2)

6.7.3 Describe how the state of oscillation can be maintained. (2)

6.

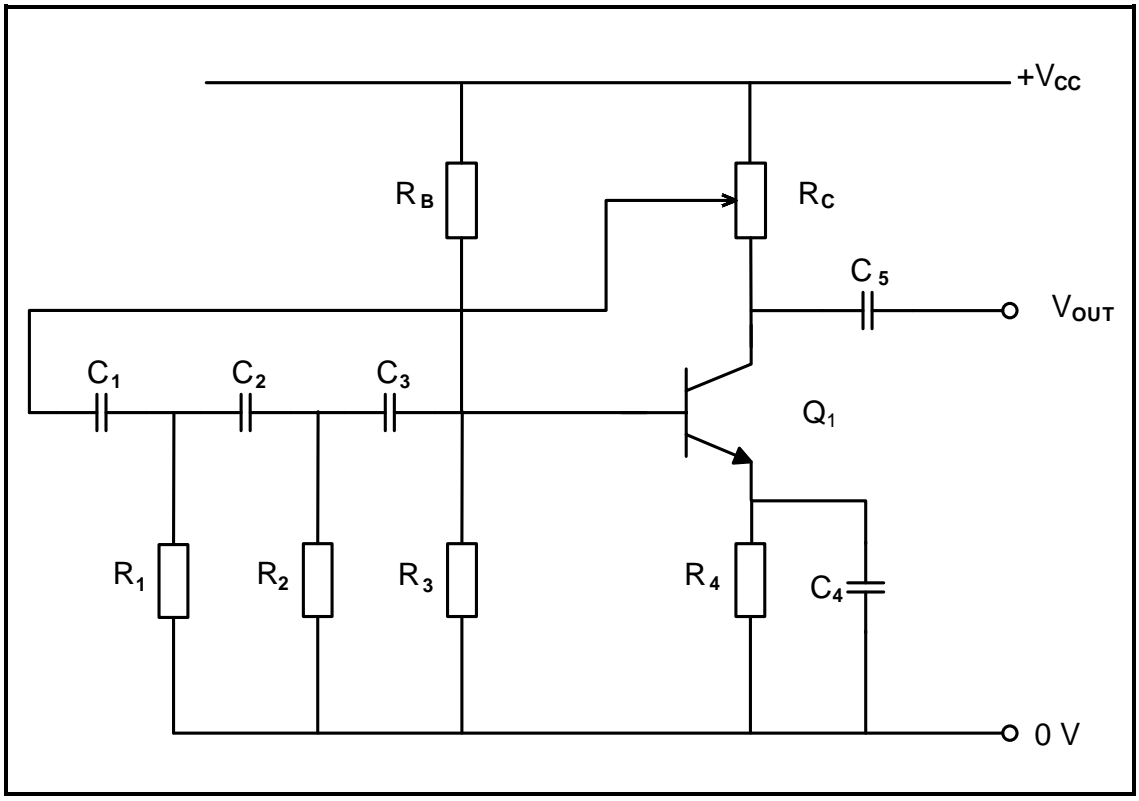

**FIGURE 6.8: RC PHASE-SHIFT OSCILLATOR**

8 Refer to FIGURE 6.8 and answer the questions that follow.

6.8.1 State ONE function of transistor $Q_1$. (1)

6.8.2 Describe how the frequency of the oscillator in FIGURE 6.8 can be adjusted if the value of the resistors are kept the same. (2)

6.8.3 Compare the feedback used in transistor amplifiers to oscillator circuits. (2)

6.9 State the difference between *LC* and *RC oscillators* with reference to frequency. (2)
**[45]**

**TOTAL: 200**

Copyright reserved

# FORMULA SHEET

## RLC CIRCUITS

$P = V \times I \times \cos\theta$

$X_L = 2\pi fL$

$X_C = \frac{1}{2\pi fC}$

$f_r = \frac{1}{2\pi\sqrt{LC}}$ **OR** $f_r = \frac{f_2 + f_1}{2}$

$BW = \frac{f_r}{Q}$ **OR** $BW = f_2 - f_1$

**Series**

$V_R = IR$

$V_L = IX_L$

$V_C = IX_C$

$I_T = \frac{V_T}{Z}$ **OR** $I_T = I_R = I_C = I_L$

$Z = \sqrt{R^2 + (X_L - X_C)^2}$

$V_T = \sqrt{V_R{}^2 + (V_L - V_C)^2}$ **OR** $V_T = IZ$

$\cos\theta = \frac{R}{Z}$ **OR** $\cos\theta = \frac{V_R}{V_T}$

$Q = \frac{X_L}{R} = \frac{X_C}{R} = \frac{V_L}{V_T} = \frac{V_C}{V_T} = \frac{1}{R}\sqrt{\frac{L}{C}}$

**Parallel**

$V_T = V_R = V_L = V_C$

$I_R = \frac{V_T}{R}$

$I_C = \frac{V_T}{X_C}$

$I_L = \frac{V_T}{X_L}$

$I_T = \sqrt{I_R{}^2 + (I_L - I_C)^2}$

$Z = \frac{V_T}{I_T}$

$\cos\theta = \frac{I_R}{I_T}$

$Q = \frac{R}{X_L} = \frac{R}{X_C} = \frac{I_L}{I_T} = \frac{I_C}{I_T}$

## SEMICONDUCTOR DEVICES

Gain $A_V = \frac{V_{OUT}}{V_{IN}} = -\frac{R_F}{R_{IN}}$ $A_V = 1 + \frac{R_F}{R_{IN}}$

$V_{OUT} = V_{IN} \times \left(-\frac{R_F}{R_{IN}}\right)$

$V_{OUT} = V_{IN} \times \left(1 + \frac{R_F}{R_{IN}}\right)$

## SWITCHING CIRCUITS

$V_{OUT} = -\left(V_1\frac{R_F}{R_1} + V_2\frac{R_F}{R_2} + \ldots V_N\frac{R_F}{R_N}\right)$

Gain $A_V = \frac{V_{OUT}}{V_{IN}} = \frac{V_{OUT}}{(V_1 + V_2 + \ldots V_N)}$

$V_{OUT} = -(V_1 + V_2 + \ldots V_N)$

## AMPLIFIERS

$I_C = \frac{V_C}{R_C}$ $V_{CC} = V_{CE} + I_C R_C$

$V_B = V_{BE} + V_{RE}$

$A_V = \frac{V_{OUT}}{V_{IN}}$

$A_I = \frac{I_{OUT}}{I_{IN}}$ **OR** $\beta = \frac{I_C}{I_B}$

$A_P = \frac{P_{OUT}}{P_{IN}}$ **OR** $A_P = A_V \times A_I$

$A = \beta_1 \times \beta_2$ **OR** $A_V = A_{V1} \times A_{V2} \times A_{V3}$

$P_{IN} = I^2 \times Z_{IN}$ **AND** $P_{OUT} = I^2 \times Z_{OUT}$

**Oscillation frequency**

$f_o = \frac{1}{2 \times \pi\sqrt{LC}}$ **OR** $f_o = \frac{1}{2 \times \pi\sqrt{6}RC}$

## GAIN IN DECIBELS

$A_I = 20\log_{10}\frac{I_{OUT}}{I_{IN}}$

$A_V = 20\log_{10}\frac{V_{OUT}}{V_{IN}}$

$A_P = 10\log_{10}\frac{P_{OUT}}{P_{IN}}$

Copyright reserved

| CENTRE NUMBER: | | | | | | | |
|---|---|---|---|---|---|---|---|

| EXAMINATION NUMBER: | | | | | | | | | | | | | |
|---|---|---|---|---|---|---|---|---|---|---|---|---|---|

**ANSWER SHEET**

**QUESTION 4: SEMICONDUCTOR DEVICES**

4.2.2

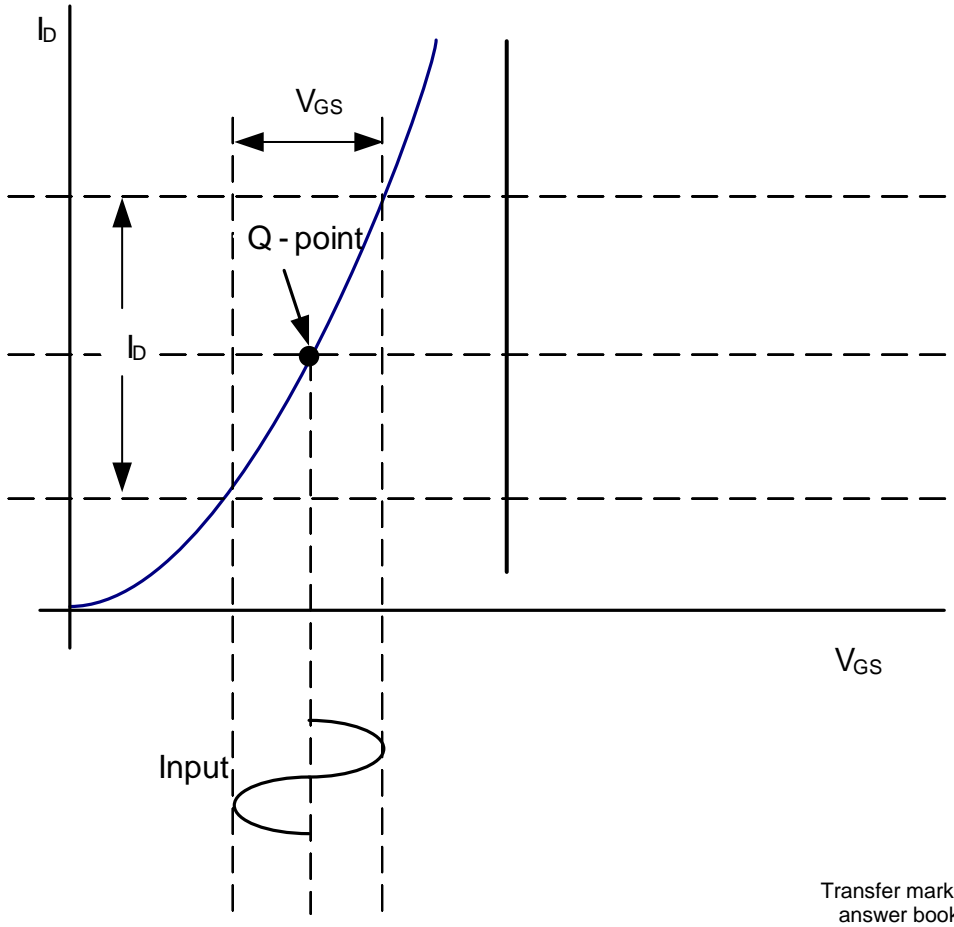


**FIGURE 4.2.2**

Transfer mark to answer book

MOD

(3)

Copyright reserved

| CENTRE NUMBER: | | | | | | | |
|---|---|---|---|---|---|---|---|

| EXAMINATION NUMBER: | | | | | | | | | | | | | |
|---|---|---|---|---|---|---|---|---|---|---|---|---|---|

**ANSWER SHEET**

4.7.3

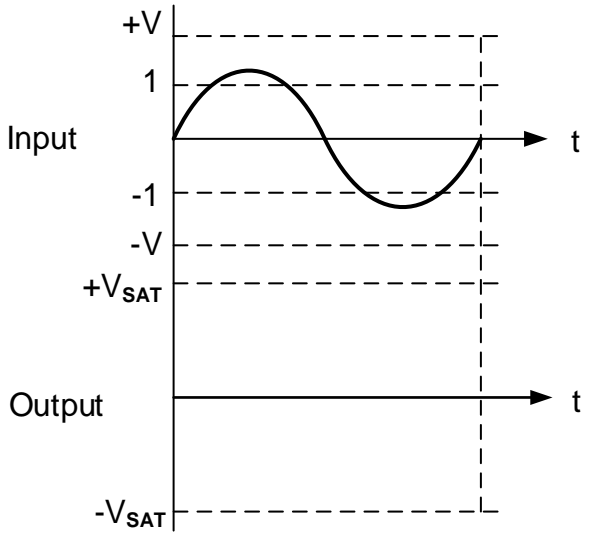


**FIGURE 4.7.3**

Transfer mark to answer book

MOD (3)

Copyright reserved

| CENTRE NUMBER: | | | | | | | |
|---|---|---|---|---|---|---|---|

| EXAMINATION NUMBER: | | | | | | | | | | | | | |
|---|---|---|---|---|---|---|---|---|---|---|---|---|---|

**ANSWER SHEET**

**QUESTION 5: SWITCHING CIRCUITS**

5.2.4

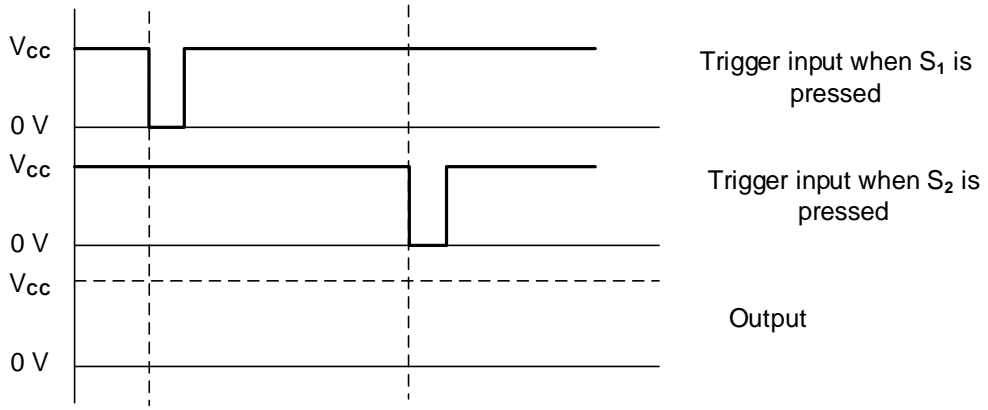


**FIGURE 5.2.4**

Transfer mark to answer book

MOD (3)

5.3.4

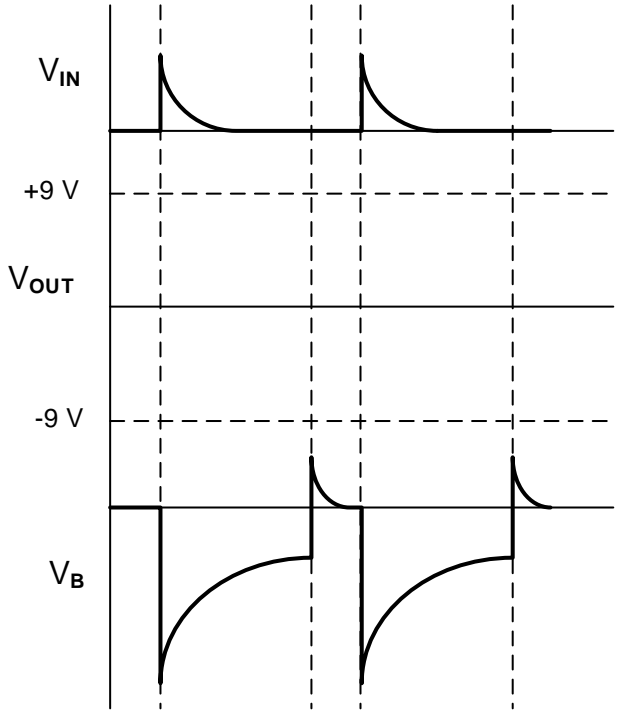


**FIGURE 5.3.4**

Transfer mark to answer book

MOD (4)

Copyright reserved

| CENTRE NUMBER: | | | | | | | |
|---|---|---|---|---|---|---|---|

| EXAMINATION NUMBER: | | | | | | | | | | | | | |
|---|---|---|---|---|---|---|---|---|---|---|---|---|---|

**ANSWER SHEET**

**QUESTION 6: AMPLIFIERS**

6.2.3

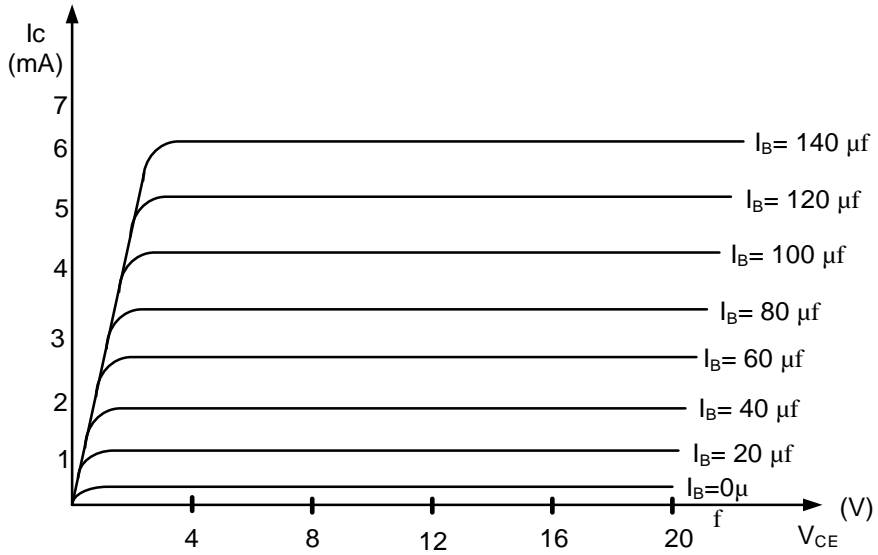


**FIGURE 6.2.3**

Transfer mark to answer book

MOD (2)

6.6.2

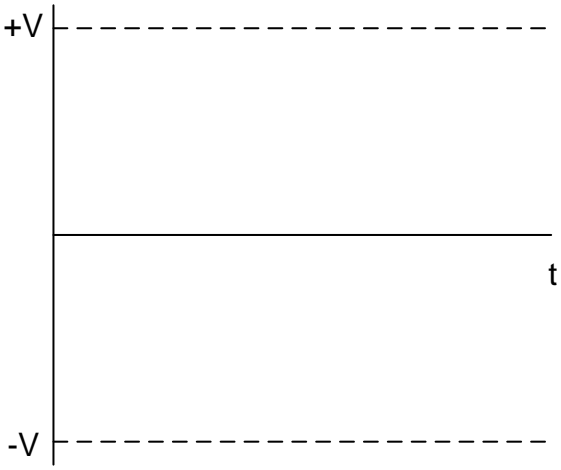


**FIGURE 6.6.2**

Transfer mark to answer book

MOD (3)

Copyright reserved